MBUYA PARENTS' SCHOOL

PRIMARY SEVEN HOLIDAY WORK FOR TERM 1 2020 - WEEK 8 DAY 1

SCIENCE.

NAME:_____ **STREAM** _____

1. Apart from carbondioxide, name one other component of air.

   _____

2. How is a mango seed dispersed?

   _____

3. Identify one sign of a child suffering from Kwashiorkor.

   _____

4. How does mulching a tomato garden make it fertile?

   _____

5. Give one advantage of an extended family.

   _____

6. Name one way a magnet is useful to a pilot of an aeroplane.

   _____

7. By what process does smoke from the kitchen get out through the chimney?

   _____

8. Why do people urinate more often on cold weather than on hot weather?

   _____

9. Where in the alimentary canal does absorption of digested food take place?

   _____

10.

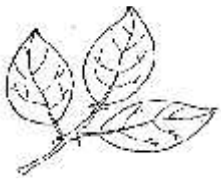

Identify the type of compound leaf drawn below.

_____

11. Give one way of caring for our eyes.

    _____

12. How long is the gestation period of a doe rabbit?

_____

13. In which way do bacteria help in soil formation?

_____

14. Why is a fresh water snail referred to as a vector?

_____

15. Write down any one PIASCY message that can protect a primary girl from sexually Transmitted Diseases.

_____

16. Where in the human body do we find a ball and socket joint?

_____

17. Of what importance is the wax found in our ears?

_____

18. Which part of a seed develops into seedlings?

_____

19. Why is bush burning a bad practice in as far as crop farming is concerned?

_____

20. Suggest one way a dairy farmer may low the quality of his milk.

_____

21. To which of levers does the simple machine below belong?

22. Give any one advantage of shadows in daily life.

_____

23. Which part of the skeleton protects the brain?

_____

24. Through what process does ice change to a liquid?

_____

25. Why is a screen very important in the construction of VIP latrine?

_____

26. State any one method of natural family planning.

PRIMARY SEVEN HOLIDAY WORK FOR TERM 1 2020 - WEEK 8 DAY 2

27. What is steaming up in cattle keeping?

_____

28. How can you as a Primary Seven pupil help in promoting immunization in his/her community?

_____

29. Why is rainy season the most suitable for farmers to plant their crops?

_____

30.

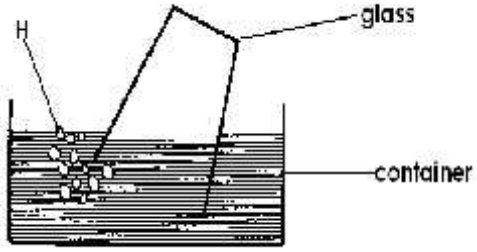

Identify the property of air shown below.

_____

31. How are onions propagated?

_____

32. Explain briefly why an iron metal is easily attracted by a magnet?

_____

33. Give any one way you can keep yourself healthy without using drugs.

_____

34. Suggest one use of carbondioxide to man.

_____

35. Name the process that enables molten wax to rise through the wick of a burning candle.

_____

36. Why is chlorophyll important to a young apple tree?

_____

37. Give any one characteristic of all arthropods.

_____

38. How do legumes help in improving soil fertility?

_____

39. To which group of fruits does passion fruit belong?

_____

40. Mention any one traditional method of preserving food.

_____

41. a) What is energy resource?

_____

b) How can mechanical energy of wind be transformed into other forms of energy.

_____

c) Apart from wind, name two other energy resources.

i) _____ ii) _____

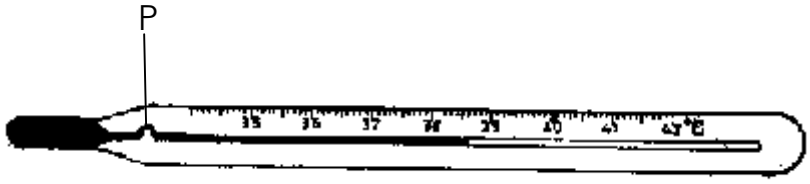

<u>Study the diagram below and use it to answer questions that follow</u>.

42. a) Give the importance of part ***P*** to the above instrument.

_____

b) What thermometric liquid is used in the above thermometer?

_____

c) Name any one part of the body where the above instrument is placed when taking temperature?

_____

d) Give any one reason why the above instrument is shaken before taking another temperature.

_____

43. a) What is poultry?

_____

b) Identify any one type of poultry.

_____

c) State any one way a poultry farmer can control parasites and diseases on his poultry farm.

_____

d) Why is the free range method preferred by many poultry farmers in rural areas?

_____

44. a) What are essential drugs?

_____

b) Give one example of a drug used to reduce pain.

_____

c) Why should drugs be kept out of reach of children in a home?

_____

d) This instruction was written on a medical form of a patient by a doctor. Tablets Flagyl 2 x 3, what does it mean?

_____

45. a) Identify one example of the following.

i) cereal crops _____

ii) perennial crops _____

b) How are the following harvested

i) root crops _____

ii) fruit crops _____

46. a) Give two factors that may cause iron to rust.

i) _____ ii) _____

b) How can a metal worker prevent iron from rusting?

_____

c) State one disadvantage of rusting to man.

47. a) Name one problem that may lead to outbreak of Cholera in an area.

_____

b) Give one disease that can result from lack of clean water to clean our bodies.

_____

c) Write down activities that can be carried out in school to solve common health problems.

_____

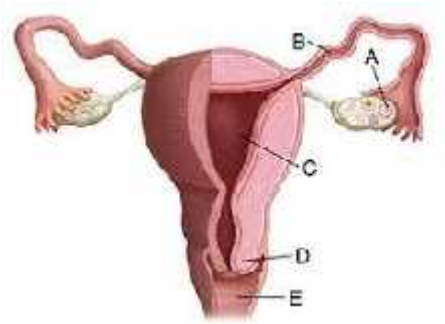

The diagram below is a human female reproductive system, study it and use it to answer questions 48.

48. a) Name the part marked **C**.

_____

b) Mark with letter ***"F"*** the part where fertilization occurs.

_____

c) What does the term "Ovulation" mean in reproduction?

_____

d) Identify any one health practice that can maintain the above system in proper working condition.

_____

49. The pitch of a guitar can be changed high or low when playing it.
    a) How can it be tuned higher?

    _____

    b) To which group of musical instrument does a guitar belong?

    _____

    c) Give one way of reproducing stored sound.

    _____

    d) Suggest one reason why sound is stored?

    _____

50. State two importance of rearing sheep in Uganda.

    i) _____

    ii) _____

    b) Name one breed of goats reared for milk in Uganda.

    _____

    c) Give any one disease that affects both sheep and rabbits.

    _____

51. a) State down two ways cholera germs enter our bodies.

    i) _____ ii) _____

    b) State the difference between a burn and a scald.

    _____

    c) Why should a person with a third degree burn be given plenty of fluids to drink?

    _____

53.

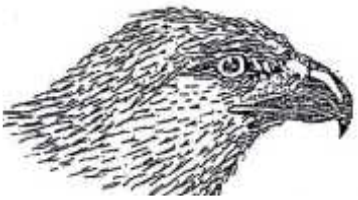

The diagram below shows the head of a bird. Use it to answer the questions that follow.

a) Name the group of birds to which the bird with the above beak belong.

_____

b) How is the above beak adapted to its function?

_____

c) Give two examples of such birds in "a" above.

i) _____ii) _____

54. Match the items in A to those in B correctly.

A	**B**
a) Plasma	help in clotting of blood
b) White blood cells	transports body materials
c) Red blood cells	fights against diseases
d) Platelets	transports Oxygen

a) Plasma _____

b) White blood cells _____

c) Red blood cells _____

d) Platelets _____

55. a) Apart from boiling, give any other method of making water safe for drinking.

_____

b) Why is distilling water not good method of preparing drinking water?

_____

c) Apart from distillation, give two other ways of obtaining clean water from muddy or dirty water.

i) _____

ii) _____

SUCCESS

MBUYA PARENTS' SCHOOL

PRIMARY SEVEN HOLIDAY WORK FOR TERM 1 2020 - WEEK 8 DAY 1

MATHEMATICS

NAME:_____ STREAM _____

1. Work out: 742 + 83.

2. Write in figures: Seven thousand seven hundred seven.

3. Simplify 8m – 5m.

4. Find the product of the next two numbers.
   1, 3, 4, 6, 7,_____ _, _____ .

5.

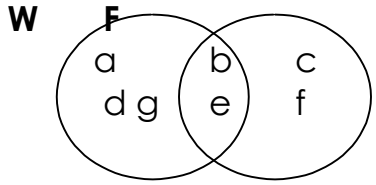

In the Venn diagram below find the complement of F.

6. Round off to the nearest hundreds 399.

7. The mean mass of 2 boys is 48kg. If the third boy joins them, their mean mass becomes 50kg. Find the mass of third boy.

8. A mathematics lesson which lasted for 2 hours 30 minutes ended at 9:30am when did the lesson begin?

9. Show the number 2314 on an abacus using beads.

10.

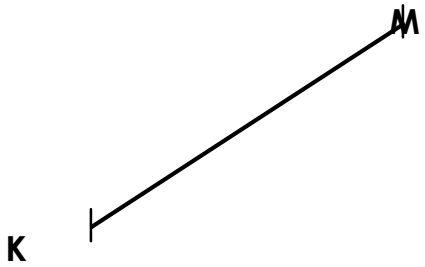

Using a ruler, a pencil and a pair of compasses only, construct a perpendicular bisector of KM.

11. In a class there are 45 girls and 15 boys. Express the number of girls as a fraction of the whole class.

12. Given that M= 8 and N=12. Find the value of M - N .

13. Work out: $111_{two} + 11_{two}$

14. The area of a rectangle is $45m^2$.

15. Find the width, if the length of 9m.

16.

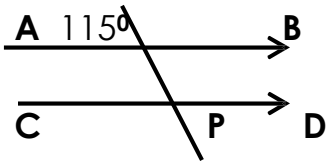

In the figure below **AB** is parallel to **CD**. Find the size of the angle marked ***P***.

17. Find the Greatest Common Divisor if 18 and 36.

18. Work out: 4 X-3

19. Ntabadde was facing South East and turned anti-clockwise through an angle of 135^0. What direction did he finally face?

20. A trader sold a chair at shs. 54,000/= and got a profit of shs. 9,000/=. How much did he buy the chair?

21. The Probability that you will fail the examination is **1**. What is the Probability that you will pass the examination?

22. Given that the current exchange rates are US$ 1 = Ugsh. 3,400.
KSh 1 = Ugsh. 34

a) How much money in Uganda shillings can I get if I have US$ 500? (3mks)

b) If a blanket costs Ugsh 102, 000, how much money in Kenya shillings can I pay for the blanket? (2mks)

PRIMARY SEVEN HOLIDAY WORK FOR TERM 1 2020 - WEEK 8 DAY 3

23.

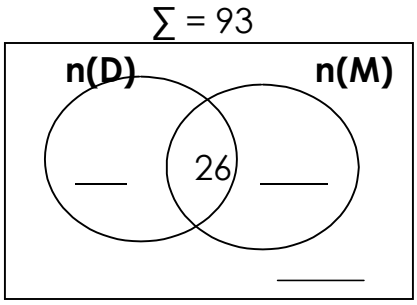

In a class of 93 pupils, 57 like Drama, 26 pupils like both Music and Drama, W like neither of the two, while (w + 40) like only Music.

a) Complete the Venn diagram. (3mks)

b) Find the value of ***W***. (2mks)

c) How many pupils do not play drama at all? (2mks)

24. a) Solve the inequality. (2msk)

i) $2 - m < 8$

ii) Find the solution set. (1mk)

b) Tony is four years younger than John. If their total age is 26 years. Find how old each of them is. (3mks)

25. a) Write down the product of the value of the underlined digits in the number 7 3 **6** 8 **5**. (2mks)

b) A bursar made receipts for tour consecutively from 10385 up to 10934. If he was using receipts of 40000/= each. How much money did he collect altogether?
(3mks)

26. A bus driver left Kampala for Masaka travelling at a constant speed of 80km/hr for 1 ¼ hours. He changed the speed to 100km/hr for ¼ hours.

a) Find the total distance from Kampala to Masaka. (3mks)

b) Calculate the average speed for the whole journey. (2mks)

27.

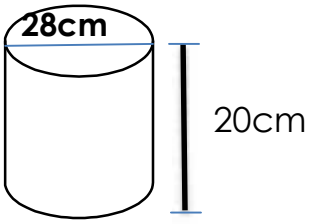

The figure below is a cylinder.

a) Find the volume of the cylinder. (2mks)

b) Work out the capacity of the tank in litres. (2mks)

PRIMARY SEVEN HOLIDAY WORK FOR TERM 1 2020 - WEEK 8 DAY 3

28. After traveling for 18km, I had covered just $\frac{2}{9}$ of my journey.
    a) How long is my journey? (2mks)

    b) If I use a taxi for $\frac{1}{3}$ of the remaining journey, what distance should I cover by taxi?
    (2mks)

29. Using a pair of compasses a rule and a pencil only, construct a quadrilateral PQRS where PQ = 7.5cm, angle PQR = 900, QR = 4cm. (5mks)

    b) (i) measure PR._____ (1mk) (ii) measure angle QPR._____(1mk)

30. On a mixed farm of there are 500 cows, 0.6 of them are heifers and the rest are bulls.
    a) What fraction of the animals are bulls? (2mks)

    b) How more heifers are there that bulls? (2mks)

31. The table below shows the marks scored by a pupil in the four subjects.

Subject	**Marks**
English	40
Science	20
Math	08
SST	22

Represent the above information on a pie chart of radius 4cm. (6mks)

32.

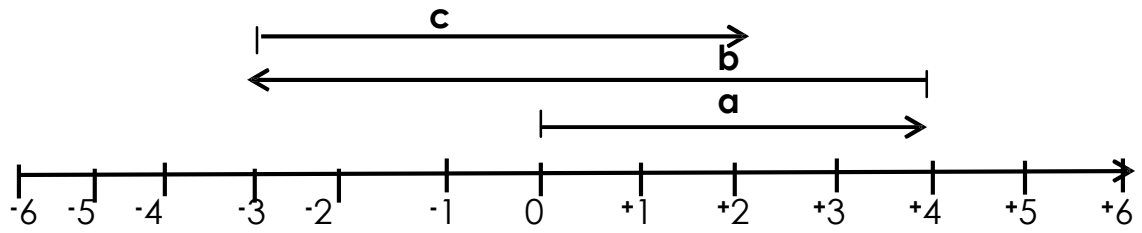

Use the number line below to answer the questions that follow.

Write the integers represented by arrows.

i) a _____ (1mk @)

ii) b _____

iii) c_____

b) Write a mathematical statement shown by the number line. (1mk)

PRIMARY SEVEN HOLIDAY WORK FOR TERM 1 2020 - WEEK 8 DAY 4

33. In a test children scored the following marks as shown.

No. of children	4	2	1	3
Score	50	60	70	80

a) How many children did the test? (1mk)

b) Find the median score. (1mk)

c) How many children got below the average mark? (3mrk)

END

MBUYA PARENTS' SCHOOL

PRIMARY SEVEN HOLIDAY WORK FOR TERM 1 2020 - WEEK 8 DAY 1

SOCIAL STUDIES

NAME:_____ STREAM _____

1. Name the element of a map that helps the map reader to show what the map is all about.

   _____

2. Mention any one Rift Valley Lake in Uganda.

   _____

3. Give any one role of the District Veterinary Officer.

   _____

4. How does the planting of trees on the slopes of mountains control landslides?

   _____

5. State any one way stone quarries are important in transport sector.

   _____

6. Apart from using elections, state any other way of getting leaders.

   _____

7. Which feature on the Uganda Coat of Arms symbolizes Wildlife?

   _____

8. Give any one factor that makes cattle rearing difficult in the Miombo woodland.

   _____

9.

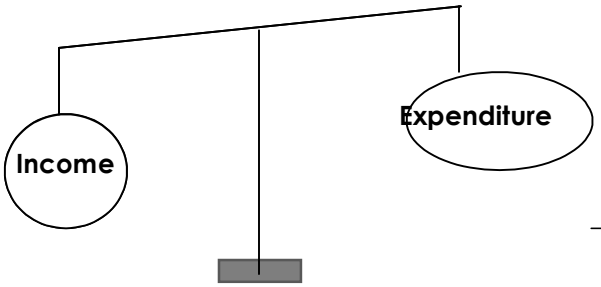

What type of budget does the diagram below show?

   _____

10. How did Sir Samuel Baker help in stopping slave trade in Acholi land?

    _____

11. How do class rules promote order in the class?

    _____

12. Name the major cash crop grown in Doho Irrigation Scheme in Uganda?

    _____

13. Give any one role played by security guards at school.

_____

14. Why are some resources referred to as renewable?

_____

15. Why are Lee ward sides of the mountains low populated?

_____

16. How did Jomo Kenyatta spearhead the need for Independence in Kenya?

_____

17. Name the first group of European explorers to come to East Africa.

_____

18. What is meant by a National Language?

_____

19. State any one advantage a farmer benefits from growing crops and rearing animals on the same piece of land.

_____

20. How can road accidents be controlled on highway roads?

_____

21. Name the type of physical feature that was formed as a result of earth rifting.

_____

22. State any one reason why a school should have a school bell.

_____

23. What role citizens play in maintaining security in their areas?

_____

24. How can teachers help to control child abuse in Uganda?

_____

25. Why do areas near the Equator have high temperature?

_____

26. State any one method that the Government can use to get the rate of population growth.

_____

27. Write down any one social contribution of the Bachwezi.

_____

28. How does Uganda Revenue Authority support the Government's National Budget?

_____

29. State any one way missionaries helped to reduce the rate of death in Uganda.

_____

30. Name any one Cardinal point of a compass.

_____

31. Give any one reason why people get loans from the bank.

_____

32. Give any one reason why Gold is not fully exploited in Uganda.

_____

33. Mention any one way hotels promote tourism in the country.

_____

34. What title is given to a person in charge of elections at a polling station?

_____

35. State one way in which a camel is important to people who live in desert areas.

_____

For questions 36-40, answer Christianity or Islamic but not both.

36. ***Either:*** According to the Bible who was instructed to build the Ark?

_____

Or: According to Islam, who was instructed to build the Ark?

_____

37. ***Either:*** Why do Christians celebrate Easter Sunday?

_____

Or: Why do Muslims celebrate Idi Elfitri?

_____

38. ***Either:*** Why do Christians repent after sinning?

_____

Or:Why do Moslems repent after sinning?

_____

39. ***Either:*** Name the first commandment according to Christianity?

_____

Or: Name the first pillar of Islam according to Islam.

_____

40. ***Either***: Give any one way Christians show respect to God during prayer?

_____

Or: Give anyone way Moslems show respect to God during prayer?

41. a) Name the first European explorer who discovered the source of the Nile.

_____

b) Why is not correct to say that the above named person was the first to see the source of the Nile?

_____

c) State any problems faced by European explorers in East Africa.

i) _____

ii) _____

42. a) Name the first Uganda to join LEGCO from Western Uganda in 1945.

_____

b) What was the function of LEGCO to the colonial government?

_____

c) Why did the people of Uganda demand representation of the LEGCO?

_____

43.

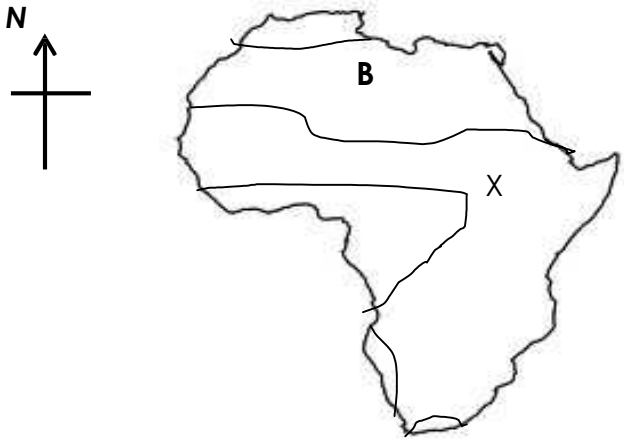

Study the sketch map of Africa and answer questions that follow.

a) Name the climatic region marked ***XXXXXXX***.

_____

b) State any one economic activity carried out by people living in region marked ***A***.

_____

c) Why is region marked with letter ***B*** not suitable for human settlement?

_____

d) On the map, show with letter **C** the Suez Canal.

_____

44. a) Which element of climate helps farmers to grow crops?

_____

b) Why is it important for farmers to know about climate changes?

_____

c) State any one way in which crop growing is difficult in a steep slopes of hilly areas.

_____

45. a) Name the British Governor who introduced cotton seeds in Uganda.

_____

b) Why did the above named British Governor introduced cotton seeds in Uganda?

_____

c) How did the following group of people benefit from cotton growing in Uganda?

i) The British _____

ii) Ugandans _____

46. a) Apart from Uganda, name another country in East Africa that is crossed by the Equator.

_____

b) How are lines of latitude helpful to a map reader?

_____

c) Apart from the equator, name other two major lines of Latitude crossing Africa.

i) _____

ii) _____

47. a) Name any one service centre where people get health services.

_____

b) State any two benefits people get from Health Centres in their community.

i) _____

ii) _____

c) Give any problem faced by the government when extending health services to people.

_____

48. a) What type of transport is suitable for transporting flowers over long distance?

_____

b) What is the advantage of transporting flowers using the above type of transport?

_____

c) Give any two reasons why the above type of transport is not commonly used in East Africa?

(i)_____

(ii)_____

49. a) State any two ways the government gets income.

(i)_____

(ii)_____

b) Give two ways the government ensures proper spending of its income.

_____

50.

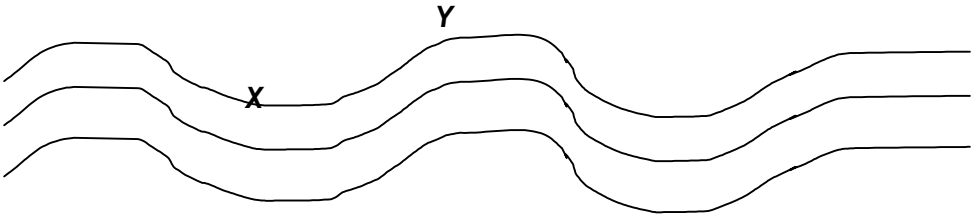

Study the diagram below and answer questions that follow.

a) What type of mountain formation is shown in the above diagram?

_____

b) Give any one example of the type of mountain shown in the diagram above in Africa.

_____

c) Name parts marked with letter **X** and **Y** on the diagram.

x _____ Y_____

<u>For questions 51-55, answer Either Christianity or Islamic but not alternatives.</u>

51. **Either:** a) Mention any two ways Jesus was tempted while in the wilderness.

(i)_____

(ii)_____

b) How is fasting important to a Christian.

_____

c) What marks the end of lent?

_____

Or: a) What is given to early morning meal for Muslims during fasting (Saum)

_____

b) What is Salat Tarawee?

_____

c) How is fasting important to a Moslem?

_____

52. **Either:** a) Name the first book in the Bible.

_____

b) What helps Christians to understand the Bible well?

_____

d) State two ways in which people misuse the Bible.

(i)_____

(ii)_____

Or: a) Name the last surat in the Qu'aran.

_____

b) What helps Moslems to interpret the Qu'aran.

_____

c) State two ways in which people misuse the Qu'aran.

(i)_____

(ii)_____

53. **Either:** a) Which prophet preached and prepared for the coming of Jesus?

_____

b) Why was the birth of Jesus fore told?

_____

c) How was the birth of Jesus different from other people?

_____

d) State any one way Christians benefited from the birth of Jesus.

_____

Or: a) Name the prophet Islam who did not see his father.

_____

b) Give one reason why the above prophet did not see his father?

_____

c) Mention any two ways the Moslems benefited from the above prophet.

(i)_____

PRIMARY SEVEN HOLIDAY WORK FOR TERM 1 2020 - WEEK 8 DAY 4

54. ***Either:*** a) What do we call a group of Christians worshiping together?

_____

b) Give any two reasons why Christians sing while worshiping.

(i)_____

(ii)_____

c) How do Christians benefit from worshiping together?

_____

Or: a) Mention only two acts Moslems perform before worship.

(i)_____

(ii)_____

b) State any two ways Moslems benefit from worship together?

(i)_____

(ii)_____

55. For both:

a) Why are the following factors considered before choosing a marriage partner?

i) Health: _____

ii) Religion: _____

b) Give any two reasons why mature people should marry.

(i)_____

(ii)_____

END

MBUYA PARENTS' SCHOOL

PRIMARY SEVEN HOLIDAY WORK FOR TERM 1 2020 - WEEK 8 DAY 1

ENGLISH

NAME:_____ STREAM _____

In each of the questions 1-5, fill in the blank space with a suitable word.

1. The 7a.m. news _____read by Apio yesterday.
2. To _____will you address the invitation card?
3. The gate-keeper was convicted _____selling the school radio.
4. When the little girl hears the _____of a snake, she gets scared.
5. The _____have been laughing because the coach fell down as he celebrated their goal.

In each of the questions 6 to 15, fill in the blank space with the correct form of the word given in brackets.

6. Paul would buy a new car if he _____enough money. (have)
7. All school children have been advised to buy
8. Can you see that picture _____? (clear)
9. I was asked three _____questions of which I was supposed to answer one. (opt)
10. The patient was _____on a mat. (lie)
11. The road _____equipment for our district has been delivered. (maintain)
12. Have you measured the _____of your son? (high)
13. Letter **'t'** appears _____in the word hottest. (three)
14. July is the _____ month of the year. (seven)
15. Everybody was delighted with the girl's _____to become a lawyer. (choose)

In each of the questions 16 to 17, re-write the sentence using the opposite form of the underlined word.

16. The scouts have managed to swim because the water is <u>rough</u>.

_____

17. The road to our village has been narrowed.

_____

In each of the questions 18 to 19, give the plural form of the given word.

18. house-wife _____

19. hoof _____

In each of the questions 20-22, re-write the sentence giving ONE word for the underlined group of words.

20. My **uncle's daughter** is completing her studies next year.

_____

21. The little boys **went on** playing although it was raining.

_____

22. We did not visit the **place where aeroplanes are kept** at the airport.

_____

In each of the questions 23 and 24, write in full, the given contraction and abbreviation.

23. He's gone _____

24. C.O.D _____

In each of the questions 25 to 26, re-arrange the given words to make a correct sentence.

25. boy stubborn has punished the been.

_____

26. the time visitors what did arrive at?

_____

In each of the questions 27 and 28, arrange the given words in alphabetical order.

27. spoon, spine, spear, spade

_____

28. test, treat, teach, trap

_____

In each of the questions 29 to 30, use each of the given words in a sentence to show that you know the difference in their meaning.

29. root _____

30. route_____

PRIMARY SEVEN HOLIDAY WORK FOR TERM 1 2020 - WEEK 8 DAY 2

In each of the questions 31 to 50, re-write the sentence as instructed in the brackets.

31. Okware is a clever boy. Okwera is also a clever boy. (Re-write as one sentence using..... as well as.....)

_____

32. The little boy played netball. The little boy played volleyball. (Re-write as one sentence using: .....both.....)

_____

33. Kithigho is not as clever as Kakwembe. (Re-write the sentence using: .....than.....)

_____

34. The girl is very short. She cannot touch the ceiling. (Re-write as one sentence using:..... enough to.....)

_____

35. Byunu is drawing a nice picture. (Re-write the sentence ending:.....by Byunu.)

_____

36. No sooner had the boys seen the teacher than they hid behind the cupboard. (Re-write the sentence using:.....as soon as .....)

_____

37. It is not good to eat before you wash your hands. (Re-write the sentence ending:.....good)

_____

38. It was not necessary for the police to arrest the News reporter. (Re-write the sentence using.....needn't.....)

_____

39. The teacher would have punished the pupils if they had made a lot of noise. (Re-write the sentences using:.....would punish.....)

_____

40. Pusk has been clearing the bush. Panya has been clearing the bush. (Re-write as one sentence using:.....and so.....)

_____

41. The farmers had harvested their crops, hadn't they? (Re-write the sentence beginning: The farmers hadn't .....)

_____

42. Maiso wanted to know where I had been the previous day. (Re-write the sentence beginning: Maiso asked, "……?"

_____

43. Having written the letter, Mbuzi took it to the Post Office. (Re-write the sentence beginning: After……)

_____

44. The story was too strange for us to believe. (Re-write the sentence using:……so…….that…….)

_____

45. Manyindo prefers sending messages on phone to writing letters. (Re-write the sentence using:……enjoys……)

_____

46. My son has been admitted to Punda University. (Form a question to the given response)

_____

47. The patient wanted some treatment but the doctors and nurses could not help him. (Re-write the sentence using:……although……)

_____

48. Tooke bought a sofa set. It was new and big. Its colour was red. It was nice and had been made in France. (Re-write as one sentence without using; and, which or that)

_____

49. Kaunga forgot the cupboard. He had put his books in it. (Re-write as one sentence using:……which……)

_____

50. Kamurali stood on a chair so as to touch the ceiling. (Re-write as two separate sentences)

_____

51. **Read the poem below carefully and then answer, in full sentences, the questions that follow.**

Ignored the school gate and crossed the fence.
When you were asked to explain,
You said that teachers also did it,
You were beaten and called names,
Why did you tell them what they knew?

You were caught making noise in class,
But you were quick to say,
You could not do it if teachers obeyed the time-table.
They made you dig for several hours,
Why did you tell them what they knew?

Your teachers made a simple mistake,
You magnified it, ridiculed your guides,
They started at you but remained silent,
From that time they denied you extra service,
Your performance dropped below average,
Why did you tell them what they knew?

Your friend reported your smoking habit,
You were called and warned
That it was bad and a health hazard,
You then questioned why teachers smoke?
That triggered your suspension for weeks,
Why did you tell them what they knew?

(Rickky Pickety)

Questions:

a) How many stanzas has the poem?

_____

b) To whom do you think this poem is addressed?

_____

c) What did the person in the poem do when he came to school late?

_____

d) What happened to the boy after giving his explanation?

_____

e) What reason did the boy give when he made noise in class?

f) Who do you think does the word 'guides' in the poem refer to?

_____

g) What happened when the boy was denied extra service?

_____

h) Why do you think was the boy suspended for weeks?

_____

i) Why does the writer blame the boy in the poem?

_____

j) Who wrote the poem?

_____

52. **Below is a programme for the Graduation Ceremony of the Nursery Pupils at Global Vine School that was held on 27th November, 2019. Study it and then answer, in full sentences, the questions that follow.**

Time	Activity	Class	Presenter	Supervisor
10.00 – 10.05	Rhyme	Lower	Eddy	Maimai Harriet
10.05 -10.15	Riddle	Upper	Emily	IthunguLoice
10.15 – 10.25	Speech	Middle	Sheila	Asimwe Harriet
10.25 –10.30	Rhyme	Upper	Sandra	Ithungu lice
10.30 – 11.00	Play	Lower	Chris (Main Actor	KabbyMaggy
11.00 – 11.10	Dialogue	Lower	Folly/Molly	Maimai Harriet
11.10 – 11.20	Poem	Middle	Sulait	MasikaProssy
11.20 –11.32	Speech	Upper	Emily	IthunguLoice
11.32 – 11.47	News	Upper	Irene	IthunguLoice
11.47 – 11.55	Song	Lower	Bob (soloist)	KabbyMaggy
11.55 – 12.00	Rhyme	Middle	Barbra	Asimwe Harriet

Questions:

a) For which institution was the above ceremony held.

_____

b) When was the Graduation Ceremony held?

_____

c) At what time did the Lower Nursery section present a play?

_____

d) Which activity was presented by all the three sections?

_____

e) Which section did not have a speech presentation?

_____

f) Who presented the Rhyme for the Lower Nursery section?

_____

g) How many activities did IthunguLoice supervise?

_____

h) Which Nursery section presented the least items?

_____

i) Who appeared on stage more than once to make presentations to the parents?

_____

j) How long did the presentation last altogether?

_____

53. **<u>The sentences below are not in the correct order. Re-write them in a correct order to formag ood sto ry ab out. "Ma n a nd H is Resources."</u>**

a) The thrown away husks may also be referred to as "chaff."
b) One of these ways is when man uses wind for winnowing.
c) This means that even if it doesn't shine our clothes can still dry.
d) Wind is also useful because it quickens the process of drying our clothes.
e) One of these resources is wind which is referred to as: "Moving air."
f) But wind can also be dangerous because it can destroy our crops, trees and houses.
g) Winnowing is the process of separating husks from grains or seeds after threshing crops.
h) Man has very many resources in his environment.
i) As a result, it helps the farmers to have what to sell and what to throw away.
j) This wind is important to man in various ways.

_____

_____

_____

_____

_____

_____

_____

_____

_____

_____

_____

_____

_____

PRIMARY SEVEN HOLIDAY WORK FOR TERM 1 2020 - WEEK 8 DAY 4

54. **Read the passage below and then answer, in full sentences, the questions that follow**.

Chinuwa lives in Kibwa village, Kenekene Sub-county. He is an old man in his early seventies. He studied up to the level of senior four and later joined the forces. He served in the Police forces for a period of 36 years. He retired in 2005 when he was sixty two years old. He now runs a small business at his home town called Kobe Trading centre.

Last July, Chinuwa travelled to Kampala so as to buy some goods for his shop. He left Kobe Town around nine o'clock. The journey to Kampala took seven and a half hours. Chinuwa got tired as a result of the long journey. He slept during the long course of the journey. He did not ease himself as they travelled. When he got out of the bus, he left as if his bladder was bursting with urine. He could not make it to the public toilets, so he eased himself on one of the bus tyres.

No sooner did Chinuwa finish to urinate than the law-enforcement officers at the Qualicel Bus Terminal caught him. They threatened to take him to the Bus Terminal Police Post. One of them said, "You will be charged with littering the park with urine. You will be fined two hundred thousand shillings."

Chinuwa pleaded with the Officers but they could not listen. He told them that due to his body complications he could not have got to the public toilets easily. He begged that they pardon him and promised never to do it again. One of the men tried to grab his identity so that they may finally arrest him. Chinuwa knelt down, begged for mercy and gave the men the only twenty thousand shillings in his pocket. The men left him and warned him never to do it again.

Questions:

a) In which village does Chinuwa live?

_____

b) How old is Chinuwa?

_____

c) In which year did Chinuwa join the Police Forces?

_____

d) Where is Chinuwa's business located?

_____

e) Why did Chinuwa travel to Kampala in July?

_____

f) At what time did the bus in which Chinuwa was travelling reach the park?

_____

g) Where did the Law-Enforcement Officers threaten to take Chinuwa?

_____

h) For what offence did the Law-Enforement Officer want to arrest Chinuwa?

_____

i) What penalty would Chinuwa face at the police post?

_____

j) Give another word or group of words with the same meaning as the underline word: '**pardon.**'

_____

55. **You have read an advert in the New Vision paper that a Sales boy/girl is needed at the Kikwara Petrol Station. Using your school address, write an official letter**

to: The Manager,
Kikwara Petrol
Station, P.O. Box
1121,
Rukirite.

Applying for the post. In your letter, indicate your age and sex. Indicate that you have completed P.7 and are waiting for the results. Do not forget to give your Mock Results where you performed very well in Mathematics.

_____
_____
_____
_____
_____
_____
_____
_____
_____
_____
_____
_____
_____
_____
_____
_____
_____
_____
_____
_____
_____
_____