MBUYA PARENTS' SCHOOL

PRIMARY FIVE HOLIDAY WORK FOR TERM 1 2020 - WEEK 8

ENGLISH.

NAME:_____ STREAM _____

Use the correct form of the word in brackets to complete each sentence

1. A cow is _____ than a cow.(big)
2. Mrs. Miiro _____ her millet last November.(harvest)
3. All those _____ must be removed right now.(leaf)
4. Mr. Chan is our _____of English this year.(teach)
5. What are you _____ in that room?(do)
6. We have _____ to help our mother today.(come)

Fill in a correct word or group of words to complete each sentence

7. My uncle is suffering _____ malaria.
8. His shoes were hidden _____ the bed.
9. Gerald is too young _____ go to school.
10. There isn't _____ sugar in the bowel.
11. My father _____my mother are good people.
12. _____is our good mechanic?

Arrange the words below in alphabetical order

13. Sudan, Gabon, Angola, Uganda

_____

14. Tame, torn, type, turn

_____

Write the following abbreviations in full

15. Sch. _____
16. Dr. _____

17. Rd. _____

Rewrite the sentences giving the plural form of the underlined words

18. I have not seen my **book** since yesterday.

_____

19. We saw an **ox** on his farm when we visited him.

_____

Give the opposite of the underlined words

20. We found a very **tall** man in the city.

_____

21. Anguyo is as **strong** as his father.

_____

Give one word for the underlined group of words

22. The **man who treats sick people** is coming here today.

_____

23. Our **head of school** is a kind man.

_____

Arrange the following words to form meaningful sentences

24. Mr. is father my Musisi

_____.

25. Your who class teacher is?

_____

26. See I will today aunt my.

_____

Arrange the following letters to form correct words

27. teersing _____

28. eneing _____

MBUYA PARENTS' SCHOOL

PRIMARY FIVE HOLIDAY WORK FOR TERM 1 2020 - WEEK 8

MATHEMATICS

NAME:_____ STREAM _____

1. Work out: 12 ÷ 2.

2. Write 49 in Roman numerals.

3. Simplify: 3a + 5 + 2a + 3

4. Kapere visited her aunt in Kenya for four weeks. Express the time kapere spent in Kenya in days.

5. Given that set K = { 1, 2, 3, 4, 5} and set M = {0 , 2 , 4 , 6}. Find n(K U M)

6. Write 20,020 in words.

7. Find the next number in the sequence: 17 , 13 , 9 , _____

8.

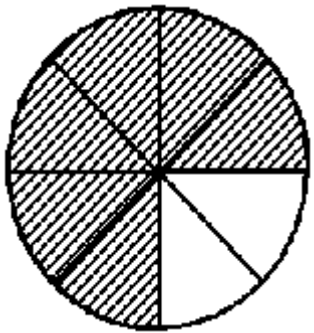

Write down the fraction of the unshaded part of the diagram below.

9. Find the missing number: 5 + $\square$ = 13

10. In a school, there are 287 boys and 319 girls. How many more girls are there in the school?

11.

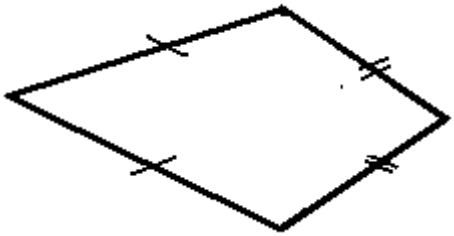

Name the figure drawn below.

12. Write 2 ¾ as an improper fraction.

13.

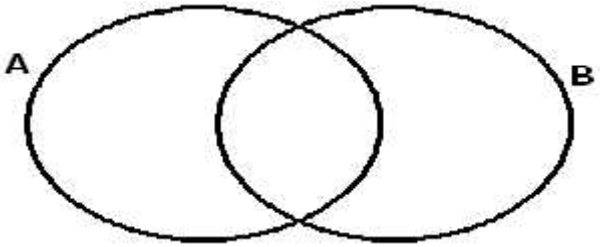

Shade A – B.

MBUYA PARENTS' SCHOOL

PRIMARY FIVE HOLIDAY WORK FOR TERM 1 2020 - WEEK 8

SST

NAME:_____ STREAM _____

1. Primary five pupils were walking North. They turned clockwise through an angle of 135^0. In which new direction were they facing?

   _____

2. State why there are many thick forests in areas around Lake Victoria?

   _____

3. Mention the name given to longitude 0^0.

   _____

4. How does river Nile contribute to the development of industries in Uganda?

   _____

5. Under what ethnic group are the Karimojong?

   _____

6. Wich instrument is used to find altitude?

   _____

7. Give one way mountains were formed.

   _____

8. State the main cause of land fragmentation in Kabale.

   _____

9. Mention one aspect of climate.

   _____

10. Why does Kampala receive convectional rainfall?

    _____

11. Mention one horst mountain in Uganda.

    _____

12. Identify one factor that has contributed to reduction of fish in lake Victoria.

    _____

13. Distinguish between an estuary and a delta.

    _____

    _____

14.

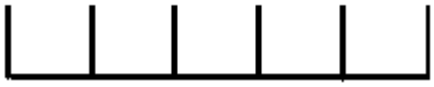

What does the map symbol below represent?

_____

15. Peter was walking home from school in the evening and his shadow was on his left. In which direction was he walking?

_____

16. Give one reason why the nomadic pastoralists like the Karimojong move to the neighbouring districts.

_____

17. What is climate?

_____

18. At what time do sea breezes take place?

_____

19. Why should a rain gauge be placed in an open flat area?

_____

20. Give one way forests are important to farmers.

_____

21. Name one district located in Central Region.

_____

22. State one disadvantage Uganda faces while carrying out trade as a result of her geographical position.

_____

23. What is a plateau?

_____

24. Which lines are drawn on a map to show places of the same air pressure?

_____

25. Atoto is a farmer in a hilly area. Give one method does he uses to reduce soil erosion?

_____

26. Explain why lake Kyoga is swampy.

_____

27. State one duty of the meteorological department in Uganda.

_____

MBUYA PARENTS' SCHOOL

PRIMARY FIVE HOLIDAY WORK FOR TERM 1 2020 - WEEK 8

SCIENCE

NAME:_____ STREAM _____

1. How is bee wax important to people?

_____

2. Give the importance of a crop in the alimentary canal of a bird.

_____

3. Give the importance of the skin to man.

_____

4. What are parasites?

_____

5. State one way HIV spreads from one person to another.

_____

6. Name the organ of the body that looks like a bean seed.

_____

7. Give one use of feathers to a bird.

_____

8. Which type of bees builds the comb?

_____

9. State one way plants benefit from animals during photosynthesis?

_____

10. What component of soil is formed from decaying plants and animals?

_____

11. Identify one practice that can prevent disease infections.

_____

12. State the importance of litter in a poultry house?

_____

13. How can a poultry farmer improve on breeds of poultry in the farm?

_____

14. How is a free-range system of poultry keeping a disadvantage?

_____

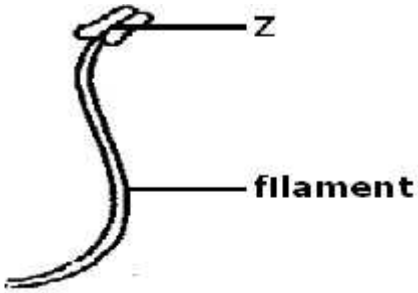

Study the diagram below and answer the questions that follow.

15. Name the part of a flower shown above.

_____

_____

15. What is the importance of part marked Z?

_____

_____

16. Mention one disease likely to affect people in a community where faeces are not properly disposed.

_____

17. Name one poultry handling structure.

_____

19. Give one condition that can encourage swarming in bees.

_____

20. How has man made good use of carbon dioxide?

_____

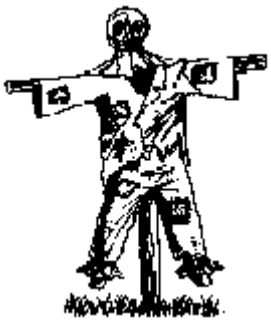

Below is a structure commonly seen in a crop garden. Use it to answer questions 21 and 22.

21. Name the structure.

_____

22. Give one pest controlled by the structure.

_____

_____

23. Point out one sign of polio infection.

_____

24. Mention one exotic breed of rabbits.

_____

25. Milk has most of the nutrients that make a balanced diet. Why is it not suitable food for a grown up person?

_____

26. From which animal is wool for making blankets got?

_____

MBUYA PARENTS' SCHOOL

PRIMARY FIVE HOLIDAY WORK FOR TERM 1 2020 - WEEK 8

RELIGIOUS EDUCATION

NAME:_____ **STREAM** _____

In this paper answer either Christianity or Islam but not both.

1. Either: What name is given to the first five books of the Old Testament.

   _____

   Or: What name is given to the first chapter of the Qur'an?

   _____

2. Either: Give a reason why Noah is remembered in Christianity.

   _____

   Or: Give a reason why Prophet Nuhu is remembered in Islam.

   _____

3. Either: Mention the last book of the New Testament.

   _____

   Or: Which book did prophet Musa receive from Allah?

   _____

4. Either: Why did God send his only son Jesus Christ into the world?

   _____

   Or: Why did Allah send messengers to human beings?

   _____

5. Either: In which book of the Bible do we learn the story of creation?

   _____

   Or: In which month do Muslims pray Tarawiih prayer?

   _____

6. Either: How did Daniel show faith to God?

   _____

   Or: Mention one thing a Muslim should before prayer.

   _____

7. Either: Why are Christians encouraged to read the Bible?

   _____

Or: Why are Moslems encouraged to read the Qur'an?

_____

8. Either: Who is a prophet according to the Bible?

_____

Or: What is a congregational prayer according to Moslems?

_____

9. Either: What was the first sin to be committed by man?

_____

Or: What was the first sin to be committed by man?

_____

10. Either: What did Jesus teach us to do to our neighbours?

_____

Or: What does Islam teach us about neighbours?

_____

11. Either: State the importance of confirmation to Christians.

_____

Or: State any one importance circumcision to Muslims.

_____

12. Either: Why is mountain Sinai important in the Christian faith?

_____

Or: Why is the cave of Hira important in Islamic faith?

_____

13. Either: On which day did the disciples receive the Holy Spirit?

_____

Or: In which month did prophet Muhammad receive the first message from Allah?

_____

14. Either: What does the term Exodus mean?

_____

Or: What does the term Hegira mean?

_____