MBUYA PARENTS' SCHOOL

PRIMARY FIVE HOLIDAY WORK FOR TERM 1 2020 - WEEK 7

ENGLISH

NAME _____STREAM _____

In each of the questions 1 to 5, fill the blank space with a correct word.

1. Neither Kato nor Ashaba _____ present today.
2. Did Racheal tell you _____ she was going?
3. You have not had lunch, _____ you?
4. The boys _____ playing tennis now.
5. James took his shoes to the _____ for mending.

In each of the questions 6 to 15, use the correct form of the word given in the brackets to complete the sentence.

6. Owen is _____ than his brother. (small)
7. The woman whom my friend married is very _____. (beauty)
8. That mechanic _____ my uncle's bicycle last week. (repair)
9. Interesting news is _____ on TV every night. (reading)
10. The three _____ were killed by John. (mouse)
11. The young boy crossed the road _____. (care)
12. Both Tom and Sarah are good _____. (debate)
13. Salongo's dog was _____ by a snake. (bite)
14. Allen took the _____ position in the race. (nine)
15. The stranger asked for water because he was _____ (thirst)

In each of the questions 16 and 17, arrange the given words in alphabetical order.

16. radio, computer, television, phone

    _____

17. pill, peace, peer, pear

    _____

In questions 18 and 19, use each of the given words in a sentence to show that you know the difference in their meaning.

18. lack _____

19. luck _____

In questions 20 and 21, write each of the abbreviations in full.

20. TV _____

21. isn't _____

In each of the questions 22 and 23, re-write the sentence giving the opposite form of the underlined word.

22. He has built a weak house.

_____

23. If you work hard, you cannot succeed in what you do.

_____

In each of the questions 24 and 25, re-arrange the given words to form a correct sentence.

24. has sick since been month Moses last.

_____

_____

25. a He permanent got has job.

_____

_____

In each of the questions 26 and 27, write the plural form of the given word.

26. wolf _____

27. lady _____

In each of the questions 28 to 30, re-write the sentence giving one word for the underlined group of words.

28. He will spend a period of ten years in America.

_____

29. Jaggwe went to the place where vehicles are repaired yesterday.

_____

30. The young cats have poured all the milk.

_____

MBUYA PARENTS' SCHOOL

PRIMARY FIVE HOLIDAY WORK FOR TERM 1 2020 - WEEK 7

MATHEMATICS

NAME _____ STREAM _____

1. Add:

$$\begin{array}{r} 64 \\ +21 \\ \hline \_\_\_\_ \end{array}$$

2. Write XXIV in Hindu Arabic numerals.

3.

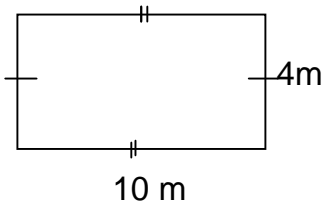

Find the total distance around the rectangle below.

4. Expand 8 4 3 6 using values.

5.

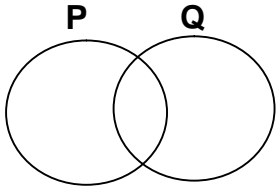

Shade **P∪Q**

6. Find the next number in the sequence.

   1, 3, 5, 7, 9, ___

7. What are the next two fractions in the sequence?

$\frac{1}{4}$, $\frac{2}{8}$, $\frac{3}{12}$, ___, ___

8. Find the LCM of 4 and 6.

9. Kimera sells 1 litre of milk at shs. 900. If Mary bought 5 litres of milk. How much did she pay?

10. Given that 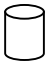 represents 5 tins. How many tins are represented by

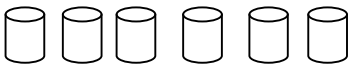 ?

11.

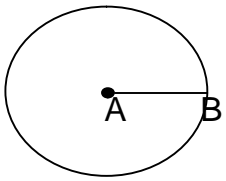

Name line AB

_____

12. What is $\frac{2}{3}$ of 12?

MBUYA PARENTS' SCHOOL

PRIMARY FIVE HOLIDAY WORK FOR TERM 1 2020 - WEEK 7

SCIENCE

NAME_____STREAM _____

1. Name the part of a skeleton which protects the brain.

   _____

2. Give the germ which causes trachoma.

   _____

3. What happens to ovules after fertilization?

   _____

4. Why are insects like bees called social insects?

   _____

5. Give one example of fungi.

   _____

6. Which process leads to formation of soil?

   _____

7. How does oiling prevent rusting in metals?

   _____

8. Mention the type of chicken kept for egg production.

   _____

9. What is the cause of dehydration in man?

   _____

Study the structure of a leaf below and answer question 10.

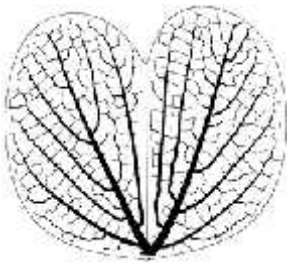

10. What type of venation is shown in the diagram above?

    _____

11. How are the feelers important to an insect?

_____

12. Name the living organism that reproduces by means of spores.

_____

13. Why is water called a universal solvent?

_____

14. State any one function of calcium in the body.

_____

15. Why do you think photosynthesis does not take place at night?

_____

16. Why should parents take their children for immunization?

_____

17. State one way in which hens are important in preventing deficiency diseases.

_____

18. Suggest one way farmers can improve the quality of local breeds of poultry.

_____

The diagram below shows a fracture. Study it and answer question 19.

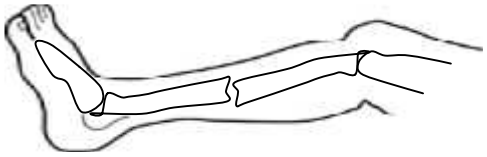

19. What first aid can you give to a casualty with an injury as shown in the diagram above?

_____

20. State any one disadvantage of too much rainfall to crop farmers.

_____

21. Give one traditional method of preserving fish used in your district.

_____

22. State any one way in which man depends on plants.

_____

MBUYA PARENTS' SCHOOL

PRIMARY FIVE HOLIDAY WORK FOR TERM 1 2020 - WEEK 7

SST

NAME _____STREAM _____

1. What is natural vegetation?

   _____

   _____

2. Name any one crop that grows well in swampy areas.

   _____

3. Give any one problem that is faced by people who live in urban areas in Uganda.

   _____

4. State any one duty of commercial banks.

   _____

5. Suggest any one way of controlling soil erosion in mountainous areas of Uganda.

   _____

6. Which country borders Uganda to the north?

   _____

7. Name the mountain in Uganda that has snow on its top.

   _____

8. Why do people cut down trees?

   _____

9. In which continent do we find Uganda?

   _____

10. In the space below, draw a map symbol for a bridge.

11. Name the major line of latitude which crosses Uganda.

_____

12. Which social service do teachers provide in a community?

_____

13. Give one basic need of a family.

_____

14. What is a landlocked country?

_____

_____

15. Give any one traditional way of preserving fish in Uganda.

_____

16. What title is given to the traditional leader of Bunyoro?

_____

17. Why do sailors need a compass?

_____

18. How is democracy practiced at your school?

_____

19. Mention the section of police which controls riots.

_____

20. How are wild animals dangerous to farmers?

_____

21. In which Stone Age period did early man discover fire?

_____

22. Name the water way that joins Lake Edward to Lake George.

_____

23. Why do tourists go to Bwindi National Game Park?

_____

24. Write NEMA in full.

_____

_____