MBUYA PARENTS' SCHOOL

PRIMARY FOUR HOLIDAY WORK FOR TERM 1 2020 - WEEK 7

ENGLISH

NAME _____STREAM _____

In each of the questions 1 to 5, complete the sentence with a suitable word or group of words.

1. I don't know _____ I put my pen.
2. Sandra eats _____ egg everyday.
3. Okello is smarter _____ Ojulong.
4. He prefers eating posho _____ rice.
5. I was taught _____ to ride a bicycle.

In each of the questions 6 to 15, use the correct form of the word given in the brackets to complete the sentence.

6. We need three _____ to plough our garden. (ox)
7. February is the _____ month in a year. (two)
8. It is always _____ in the morning. (sun)
9. _____father is a doctor. (He)
10. Moses is _____ in the pool. (swim)
11. The _____ of this classroom is eight metres. (wide)
12. Nakato is _____ than Babirye. (fat)
13. We shall be _____ football tomorrow. (play)
14. A _____ driver cannot cause accidents. (care)
15. The _____ have been punished by the police officer. (thief)

In each of the questions 16 and 17, arrange the given words in alphabetical order.

16. zebra, lion, tiger, cat

    _____

17. bar, badge, base, bag

    _____

In each of the questions 18 and 19, write the complete form of the given words.

18. Rd. _____

19. can't _____

In questions 20 and 21, re-arrange the given words to form a correct sentence.

20. long The is journey

_____

21. chased The rat a cat

_____

In each of the questions 22 and 23, write the plural of the given word.

22. knife _____

23. goose _____

In each of the questions 24 and 25, use each of the given words in a sentence to show that you know the difference in their meanings.

24. hear

_____

_____

25. here

_____

_____

In each of the questions 26 and 27, re-write the sentence giving the opposite of the underlined word.

26. Mukasa's auntie has gone to Nairobi.

_____

27. My brother has got a rough skin.

_____

In each of the questions 28 to 30, give a single word for the underlined group of words.

28. The three young pigs look healthy.

_____

29. We come to school every day.

_____

30. The man who mends shoes has done a good job.

_____

MBUYA PARENTS' SCHOOL

PRIMARY FOUR HOLIDAY WORK FOR TERM 1 2020 - WEEK 7

MATHEMATICS

NAME _____ STREAM _____

1. Add:
   $$\begin{array}{r} 5\ \ 0 \\ +\,3\ \ 9 \\ \hline \_\_\_\_ \end{array}$$

2. What is the place value of 4 in 462?

3.

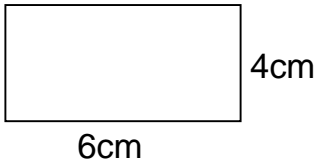

Work out the area of the figure below.

4. What number has been expanded?
   (3 x 100) + (4 x 10) + (6 x 1)

5.

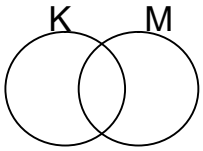

Shade K∪M

6. Find the next number
   0, 3, 6, 9, __

7. Subtract: $\frac{3}{5} - \frac{2}{5}$

8. Write as multiplication.
   6 + 6 + 6 + 6 = ___ x ___

9. 1 book costs sh. 500. How much do 5 books cost?

10. If 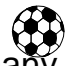 stands for 5 balls, how many balls are represented by 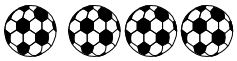 ?

11. Given that set K = {Days of the week}
Find n(K)

12.

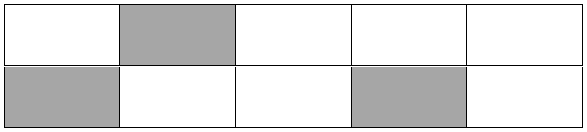

What fraction is the unshaded part?

13. Write 463 in words.

14. How many legs do 7 cows have?

15. Change 5kg to grams.

16.

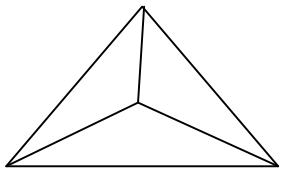

How many triangles can you see in the figure below?

17. Find the missing number.
☐ - 8 = 4.

18.

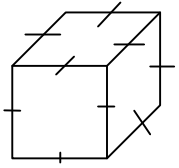

Name the figure below.

19.

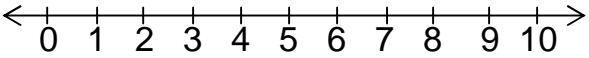

Use a number line to add 4 + 3.

20.

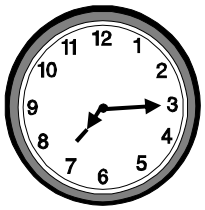

What time is shown on the clock face below?

_____

MBUYA PARENTS' SCHOOL

PRIMARY FOUR HOLIDAY WORK FOR TERM 1 2020 - WEEK 7

SCIENCE

NAME _____STREAM _____

1. Name the gas that supports burning.

   _____

2. Why do we boil water for drinking?

   _____

3. What name is given to food made by green plants?

   _____

4. Give one way of controlling polio.

   _____

5. Write down one animal that can live both on land and in water.

   _____

6. What is a seedling?

   _____

7. Name the sense organ for hearing.

   _____

8. Why do some plants climb others?

   _____

9. Write P.H.C in full.

   _____

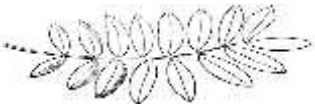

The diagram below shows a type of leaf. Study it and answer question 10.

10. Name the type of leaf shown above.

    _____

11. Give one way people contaminate water.

    _____

12. Give one method of controlling soil erosion in hilly areas.

_____

13. Why can't plants make their own food at night?

_____

14. How do insects reproduce?

_____

15. How is rusting similar to burning?

_____

_____

16. Name one place where germs are found.

_____

17. Give one exotic breed of rabbit.

_____

18. Why do some objects float on water?

_____

19. How are flowers important to plants?

_____

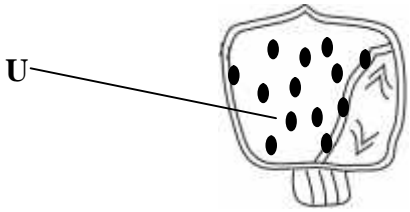

<u>The diagram below is of a maize seed. Use it to answer question 20.</u>

20. Name the part labelled u.

_____

21. How are gills useful to a fish?

_____

22. State any one good eating habit.

_____

23. Why can't a mushroom make its own food?

_____

24. Write any one perennial crop.

_____

MBUYA PARENTS' SCHOOL

PRIMARY FOUR HOLIDAY WORK FOR TERM 1 2020 - WEEK 7

SST

NAME _____STREAM _____

1. Give the local name for Mt. Elgon.

   _____

2. Why do people grow sugarcanes?

   _____

3. Name the local language spoken mostly in central Uganda.

   _____

4. What title is given to the head of Police in Uganda?

   _____

5. Which school symbol helps pupils to be identified?

   _____

6. State the importance of a blacksmith in a community.

   _____

7. Name the largest lake in Uganda.

   _____

8. Give one animal from which we get fur.

   _____

9. Why do people save money?

   _____

10. What are cash crops?

    _____

11. Mention any one cardinal point of a compass.

    _____

12. Name the major line of longitude which is 0^0.

    _____

13. In the space below, draw the map symbol for dam.

14. Who is the current minister of Education and Sports in Uganda today?

_____

15. Give one activity farmers do in the dry season.

_____

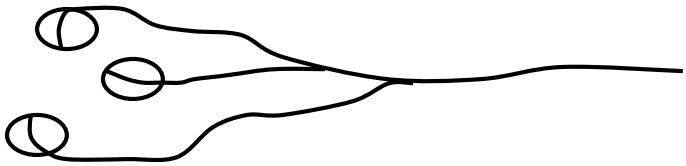

The diagram below shows a tool of early man. Study it and answer question 16.

16. Name the tool shown above.

_____

17. Give one duty of the Bank of Uganda.

_____

18. Mention any one form of child abuse.

_____

19. Give one reason why few people use aeroplanes to travel in Uganda.

_____

20. State the importance of planting trees in our school compound.

_____

21. What title is given to the cultural head of Buganda kingdom?

_____

22. Why do people keep money in banks?

_____