MBUYA PARENTS' SCHOOL
P.7 HOLIDAY PACKAGE WEEK II
ENGLISH

NAME: _____STREAM _____

In questions 1 – 5, fill in the blank spaces with the most suitable word.

1. From _____ have you borrowed that text book?

2. _____ Kaitesi nor Obura attended the wedding.

3. We are looking _____ to write Primary Leaving Examination in November.

4. Musisi is now a _____ because his wife is dead.

5. Agaba is such _____ honest man that all people like him.

In each of the questions 6 – 15, use the correct form of the word given in brackets to complete the sentences.

6. Okello's _____ pleased all teachers. (speak)

7. The visitor talked about the _____ of conserving our environment. (important)

8. A friend of _____ will travel to Nairobi next Sunday. (we)

9. _____ cyclist rarely causes accidents. (care)

10. My elder sister has _____ my school fees. (pay)

11. Pupils usually go for tours _____ a term. (one)

12. Six _____ were given time to pay their last respects to the dead. (mourn)

13. Uncle Charles read the Bible verse _____ (he)

14. Kabuye is the _____ of the two boys in air family. (fat)

15. A _____ bed is more expensive than a metallic one. (wood)

In each of the questions 16 – 17, arrange the words in alphabetical order.

16. wind, window, widow , widower

_____

17. signal, weather, report, spouse

_____

In questions 18 – 20, write in full.

18. Hon. _____

19. Shan't _____

20. Rev. _____

In questions 21 – 22, re-write the sentences giving the plural form of the underlined words.

21. They used a piece of cloth to clean their <u>golden ring</u>.

_____

22. There will be few applicants for the <u>vacancy</u> advertised.

_____

In questions 23 – 24, use each of the words in a sentence to show that you understand their difference in meaning.

23. fare _____

24. fair _____

In questions 25 – 27, give the opposite of the underlined words.

25. The <u>proposers</u> cheered very loudly.

_____

26. Okutho <u>agreed</u> with the traffic officers.

_____

27. The bride was <u>smartly</u> dressed.

_____

In questions 28 – 30, write the sentences giving one word for the underlined words.

28. She wrote her application letter <u>with a lot of care</u>.

_____

29. The carpenter has made dour boxes <u>where the dead bodies will be buried</u>.

_____

30. Our <u>uncle's son</u> is getting married next Saturday.

_____

MBUYA PARENTS' SCHOOL
P.7 HOLIDAY PACKAGE TERM ONE – 2020

MATHS:

1. Add: 27 + 13

2. Simplify: 8K – 5K + 2K

3.

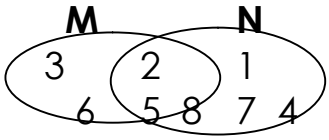

In the Venn diagram below, find the number of elements of the complement of M.

4. Write 104044 in words.

5. Divide: $1\frac{3}{4} \div \frac{1}{4}$

6. What is the additive inverse of -9?

7. Find the next number in these sequence:1, 2, 4, 5, 7, _____

8. A math's test started at 10:30am and lasted for 2 hours and 30 minutes. At what time did it end?

9.

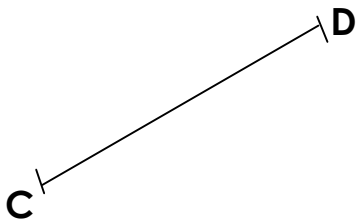

Using a ruler, a pencil and a pair of compasses only, construct a perpendicular bisector of line CD.

10. Simplify: (2b – 2a) – (2a + b)

11. Find the mode of the following numbers:6, 0, 5, 2, 0, 8, 6, 7, 6

12. Change 0.24km to metres.

13. Subtract 209.75 from 342

14.

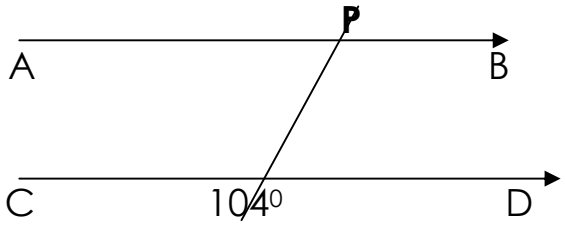

In the diagram below, AB is parallel to CD. Find angle P.

15. Divide: 505 by 5

16. Solve for y if 3y – 4 = 11

17. Find the mean of 3x, 6, x and 2

18. The LCM of two numbers is 36 and GCF is 3. If one of the numbers is 9. Find the other number.

19.

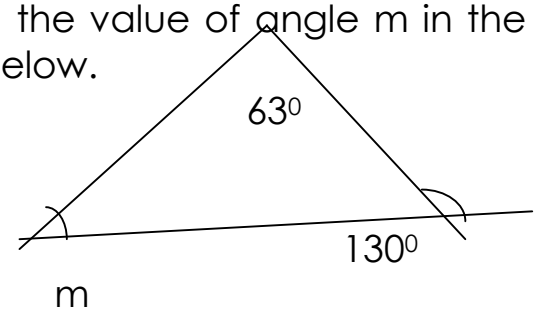

Find the value of angle m in the figure below.

20. The probability of Moses to go to school is $\frac{4}{7}$, what is the probability that Moses will stay at home?

SST: WEEK II TERM I 2020

1. How does terracing help in controlling soil erosion.

.....

2. Give the meaning of term wild life.

.....

3. Why are houses in the desert built with flat roofs?

.....

4. State one danger of floods to people.

.....

5. Why is weather forecasting information important to people?

.....

6. How does a museum promote economic development in a country like Uganda?

.....

7. Without a dog, early man's life would have been very difficult. Explain this phrase.

.....

8. Why are imported goods more expensive that locally manufactured good?

.....

9. In which way are carpenters at times dangerous to the environment?

.....

10. Other than Mombasa, name another sea port in E. Africa that serves Uganda.

.....

11. What are common wealth countries?

.....

12. Why should workers sleep near the industries where they work?

.....

13. Which nationals built the Tazara – railway?

.....

14. Who were the bores in South Africa?

.....

15. Give the meaning of the term nationalism.

.....

16. How does charcoal burning affect the environment?

.....

17. What factor attracted the whites to settle on the Kenya high land?

.....

18. How are clans important to people?

.....

19. State the importance of International Date Line to the word community.

.....

20. Why should a good school have a school timetable?

.....

21. Give one negative effect of the expulsion of the Asians from Uganda during Amin's time.

.....

22. Why are there so many tsetse flies in Miombo woodland?

.....

23. Identify a reason why most whites who came to East Africa first visited the Sultan of Zanzibar before entering the interior.

.....

24. Who was Allidina Visram?

.....

25. State the importance of human rights commission.

.....

26. Which country in Africa has the best air transport system?

.....

27. Give the role played by Lord Delamere in Kenya.

.....

28. Which type of wood is got from natural forests?

.....

29. Mention one role played by NARO.

.....

30. What title is given to the person who chairs all parliamentary meetings?

.....

31. What brings about land fragmentation?

.....

32. In which way are banks important to schools?

.....

33. Why was Uganda called the pearl of Africa?

.....

34. Give one contribution played by Dr. Albert Cook in Uganda.

.....

35. State the cause of the high levels of illiteracy in Uganda.

.....

<u>For questions 36-40, answer either Christianity or Islamic questions but not both.</u>

36. Either: What general name is given to the first books in the bible?

.....

OR: Why do Moslems go for Juma prayers?

.....

37. Either: What does the term Incarnation mean?

.....

OR: What does the term Allah Akbar mean?

.....

38. Either: What happened to Jesus at Calvary?

.....

OR: Why did Mohammad go to medina in 622 AD?

.....

39. Either: Why do Christians receive Holy Communion?

.....

OR: Why do Moslems go to Mecca?

.....

40. Either: Give a reason why good Christians should repent after sinning.

.....

OR: Give one reason why a good Moslem should repent after sinning.

.....

SCIENCE WEEK 11 TERM 1 2020:

1. Mention one artificial source of light used in your community.

……

2. State any one advantage of using artificial insemination in a cattle farm.

……

3. Arrange the following living organisms to produce a food chain
Sheep, coach grass, bacteria, man

……

4. Which human activity can lead into desertification?

……

5. Mention the process used for preparing sisal to obtain fibre.

……

6. What is monoculture?

……

……

7. Give one example of a non-ruminant animal.

……

8. Why is a moon not regarded as a natural source of light?

……

9. What is the effect of over cultivation to a garden?

……

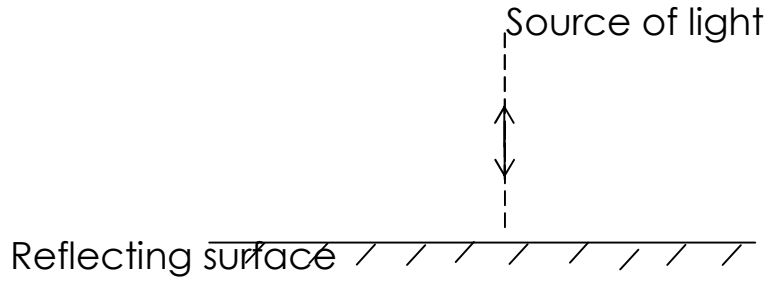

Study the diagram below and use it to answer question 11.

10. Name the light ray.

……

11. What is crop rotation?

……

……

12. Point out the excretory organ that helps release urine out from your body.

……

13. Identify the common vaccine given to people who usually travel abroad.

……

14. Write E.m.f in full.

.....

15. What name is given to the second stage of a grasshopper?

.....

16. Identify what protects the tip of a growing lemon plant.

.....

17. Name the organism that spreads bilharzia.

.....

18. Why is clay soil the best suited for pottery and brick making?

.....

19.

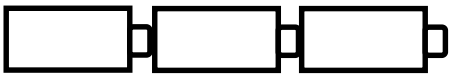

Workout the amount of power below.

20. State the advantage to a plant with few stomata growing in a semi-arid area.

.....

21. What causes anemia in children?

.....

22. Give one example of a root crop pest.

.....

23. How is cellulose useful in the digestive system of a cow?

.....

24. In the space given, draw a canine tooth.

25. Name any one tool used for measuring length.

.....

26. In which way can the presence of snakes in a crop garden be of an advantage to a farmer?

.....

27. Why is the study of population in a district or country very important?

.....

28. Why is an electric switch of value in a circuit?

.....

29. State one way you can reduce friction in the moving parts of a machine.

.....

30. How can people obtain tidal energy?

.....